Name Date

Adding numbers to make 10

5 + 5 =

8 + 2 =

3 + 7 =

1 + 9 =

9 + 1 =

7 + 3 =

2 + 8 =

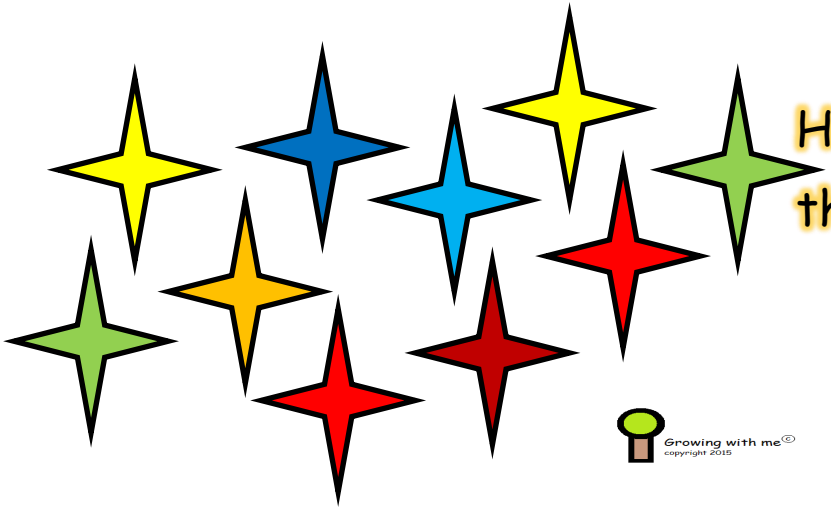

How many stars are there?

Growing with me©
copyright 2015